Farmer Fan's Farm

I can solve problems about capacity and volume.

Colour the right amount of water in each jug to give Farmer Fan's animals a drink. Then cut the jugs out and stick them below the correct animal.

horse	cow	pig	sheep	chicken
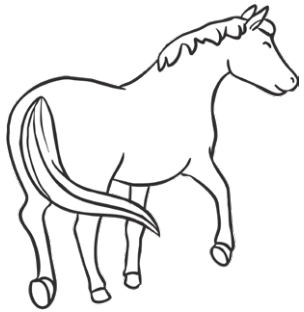	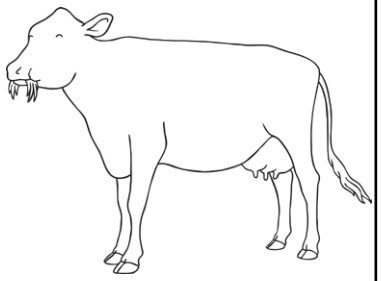	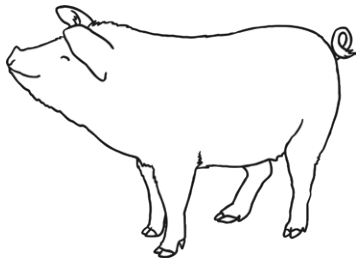	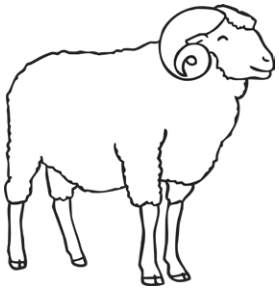	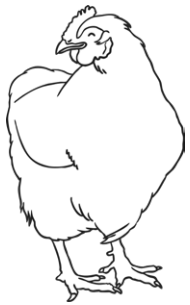

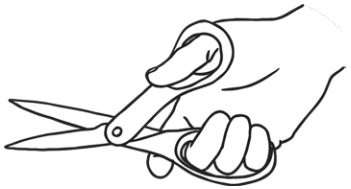

drinks the most → drinks the least

3 units	1 units	5 units	2 units	4 units
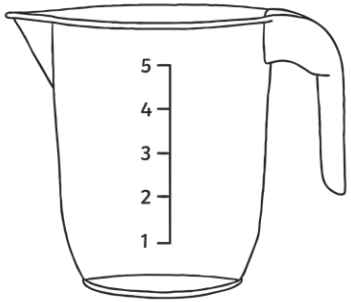	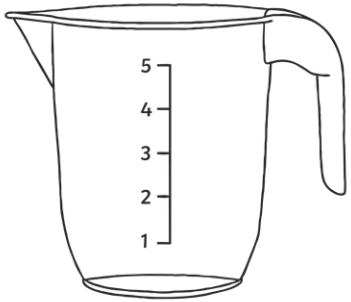	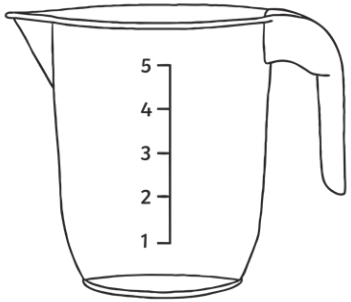	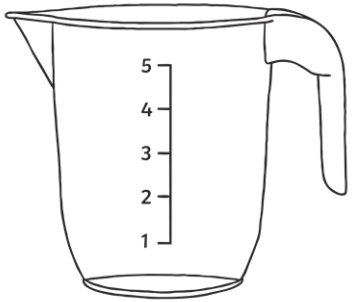	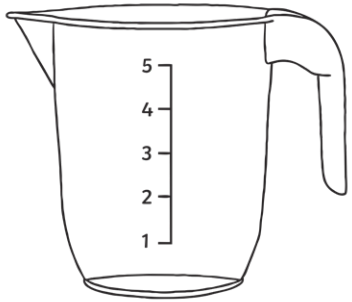

twinkl.com

Farmer Fan's Farm **Answers**

I can solve problems about capacity and volume.

Colour the right amount of water in each jug to give Farmer Fan's animals a drink. Then cut the jugs out and stick them below the correct animal.

horse	cow	pig	sheep	chicken
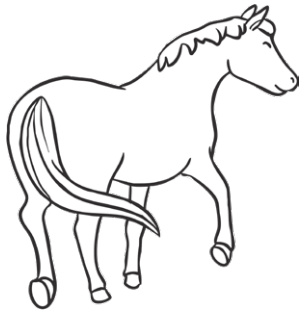	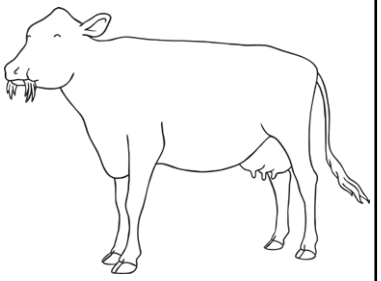	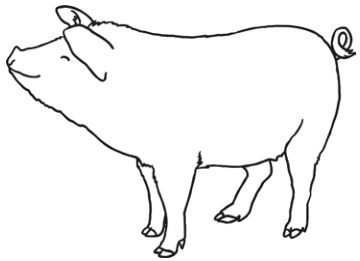	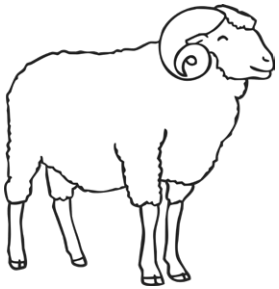	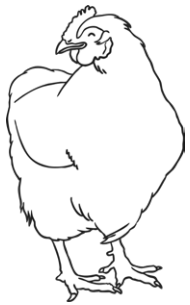
5 units	4 units	3 units	2 units	1 unit
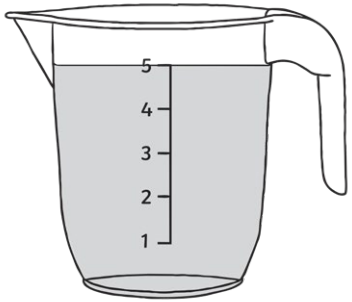	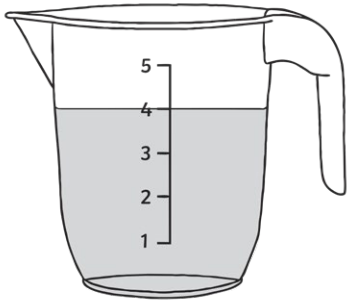	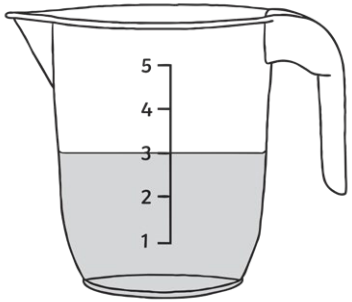	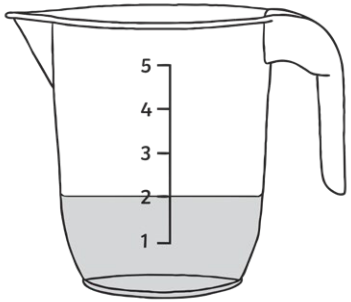	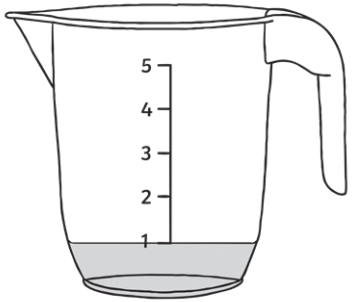

drinks the most → drinks the least