Three little pigs tens frame

Count how many objects there are in each tens frame and write the amount underneath. Then Count how many spaces are left and write that number down. Can you complete the addition sum?

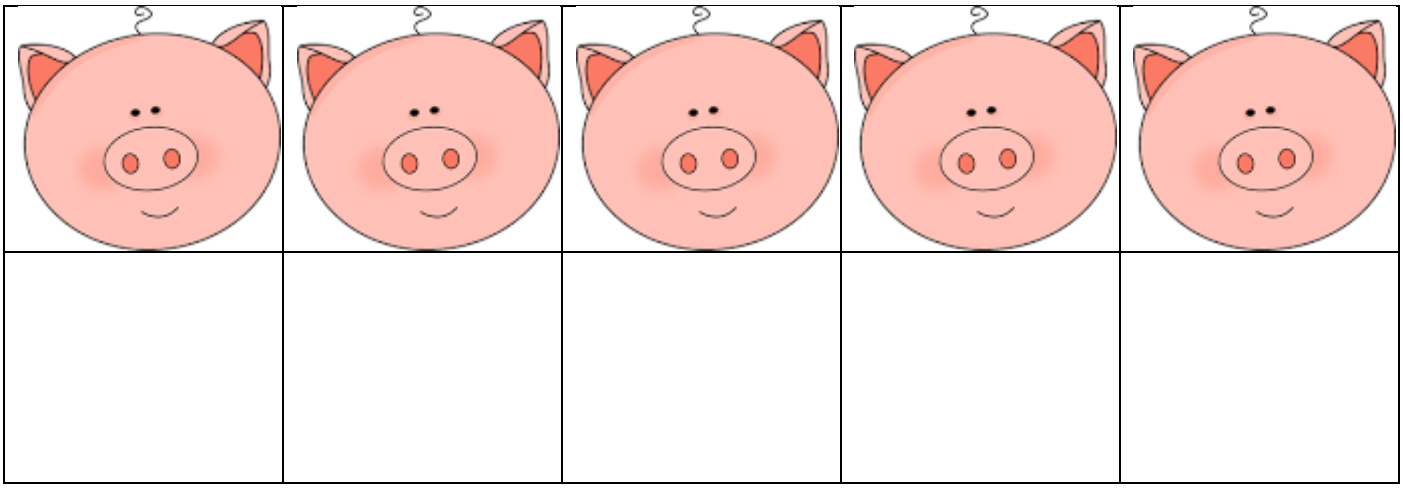

------- + ------- =

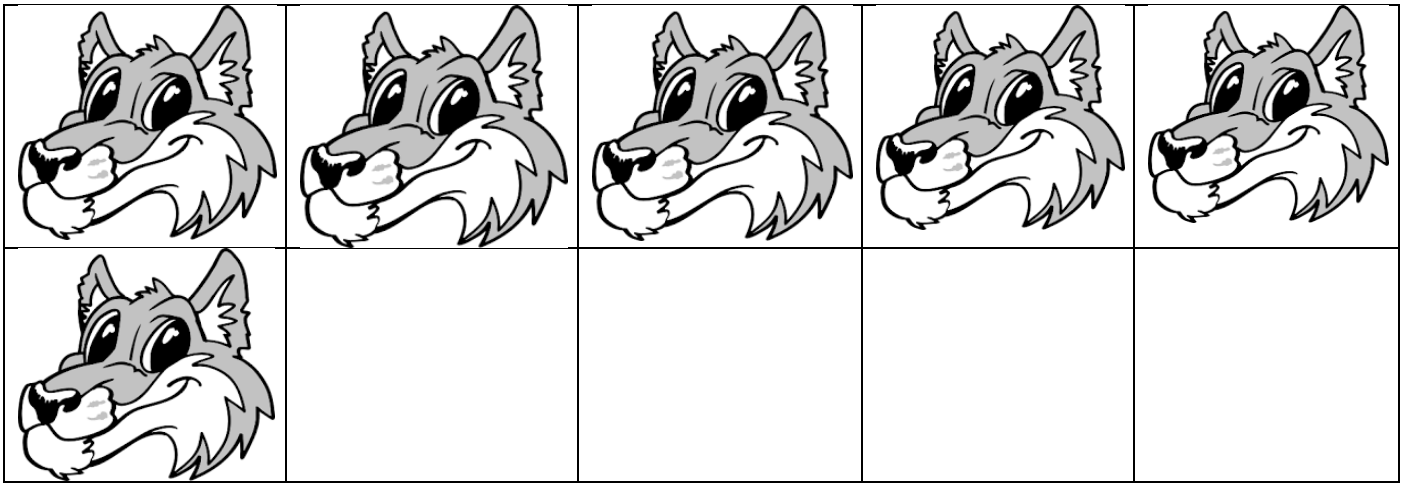

------- + ------- =

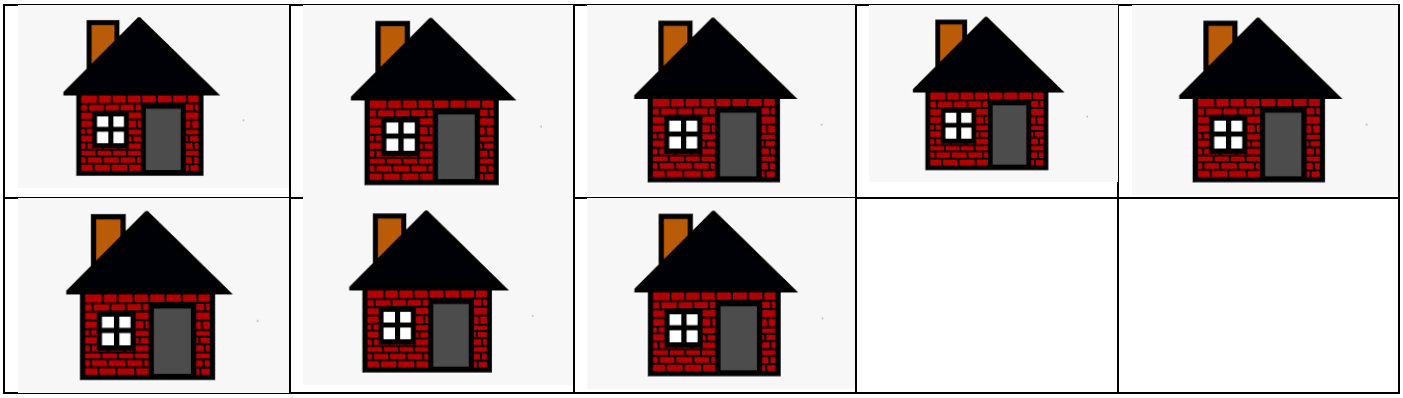

------- + ------- =

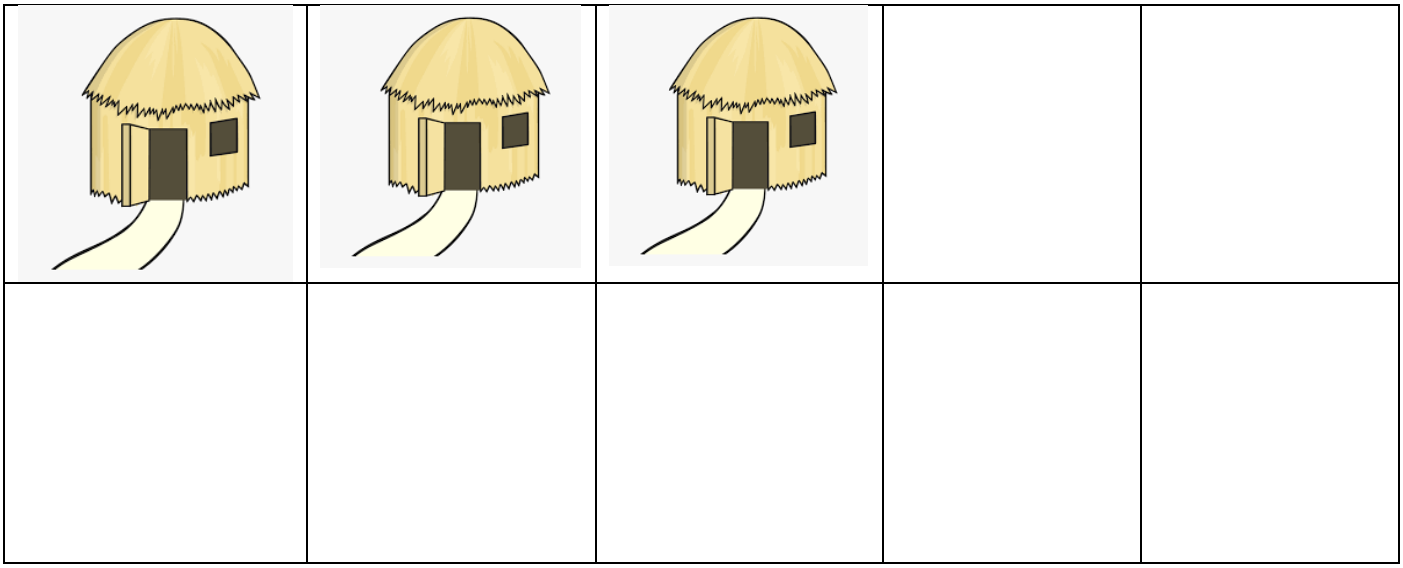

-------- + ------- =