Three little pigs tens frame

Count how many objects there are in each tens frame and write the amount underneath

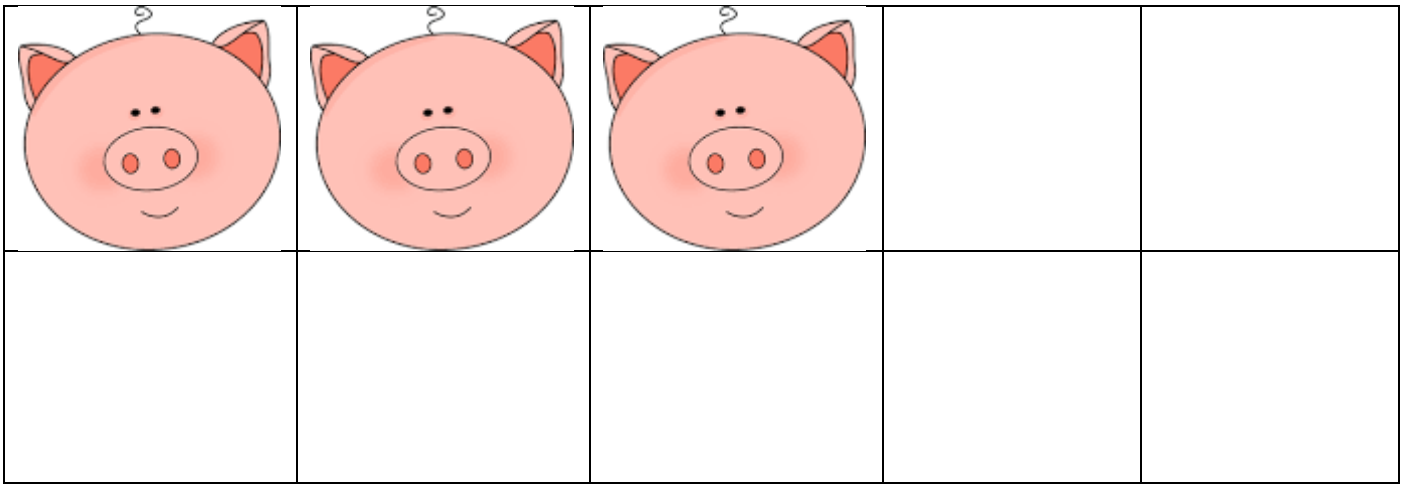

How many? ----------

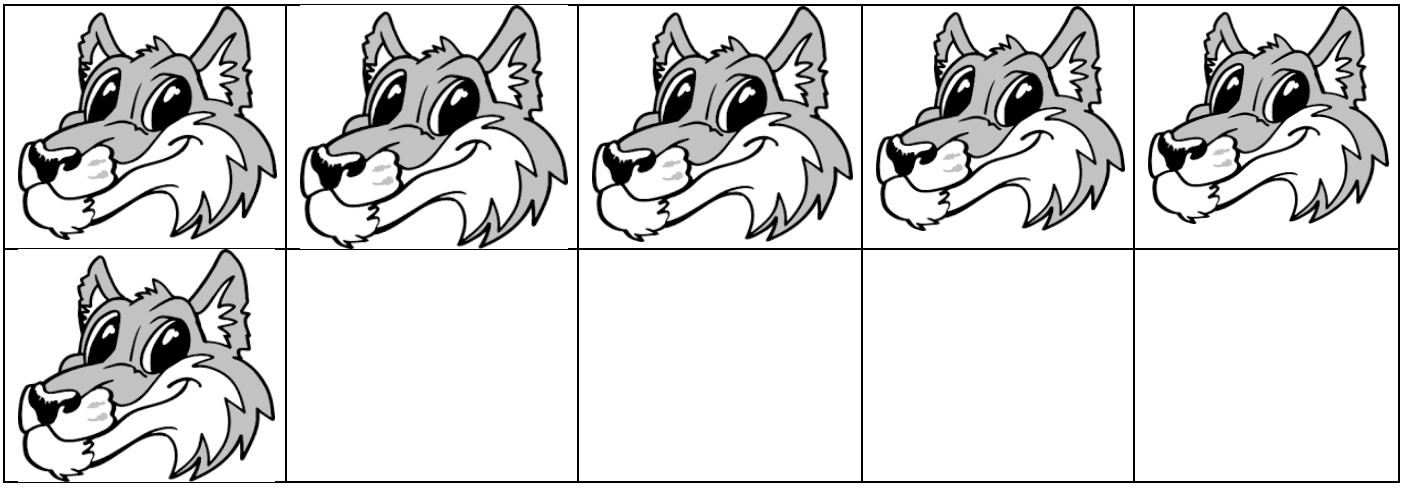

How many? ----------

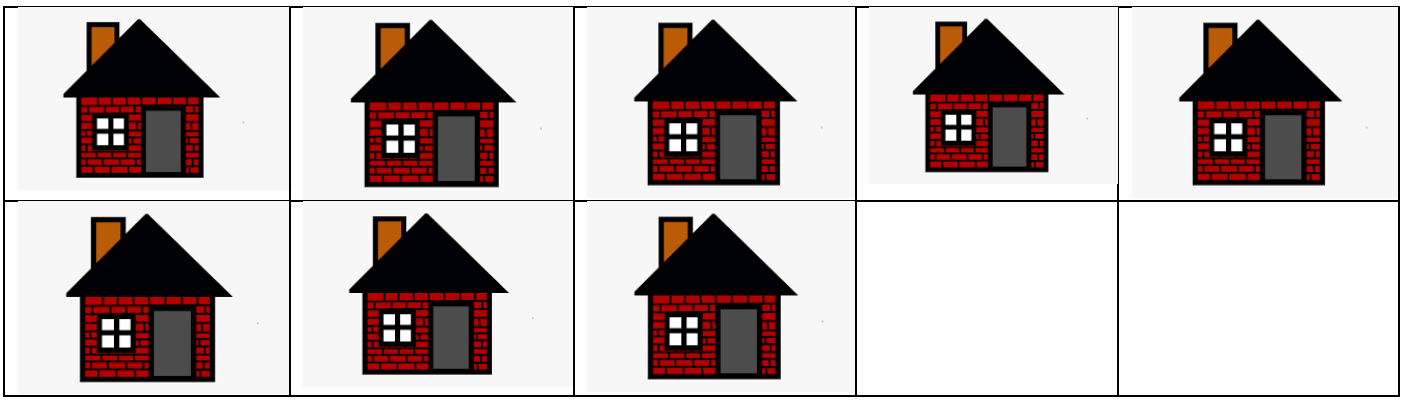

How many? ----------